Najkrótszego węża pokoloruj na zielono, a najdłuższego na brązowo.

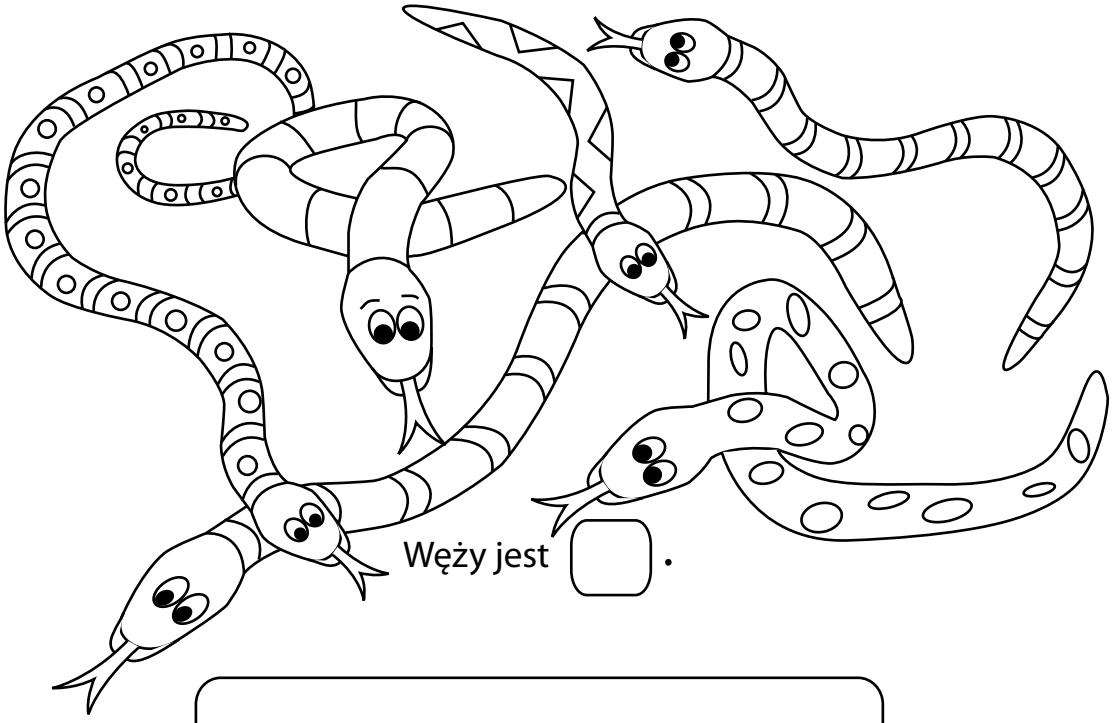

Policz, ile jest wszystkich węży. Uzupełnij odpowiedź.

Węży jest ☐ .

Pokoloruj obrazek według opisu:

1 niebieski

2 zielony

3 pomarańczowy

4 żółty

5 brązowy

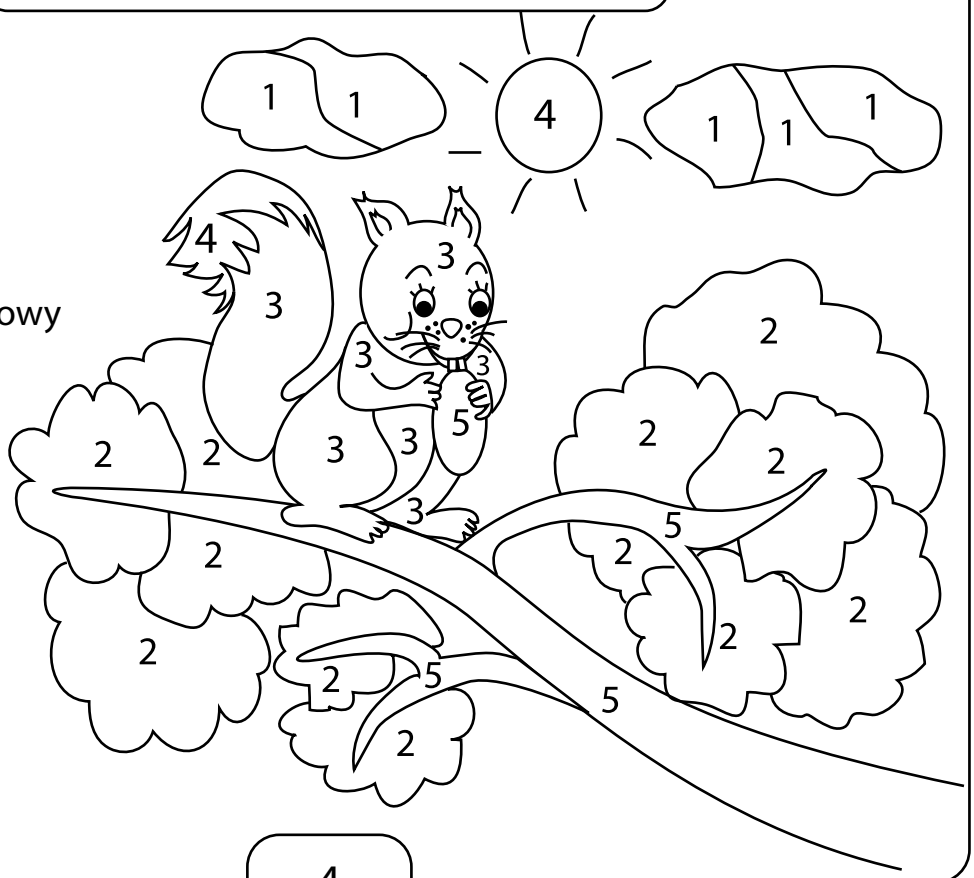

Ponumeruj wszystkie jelenie. Pokoloruj obrazek.

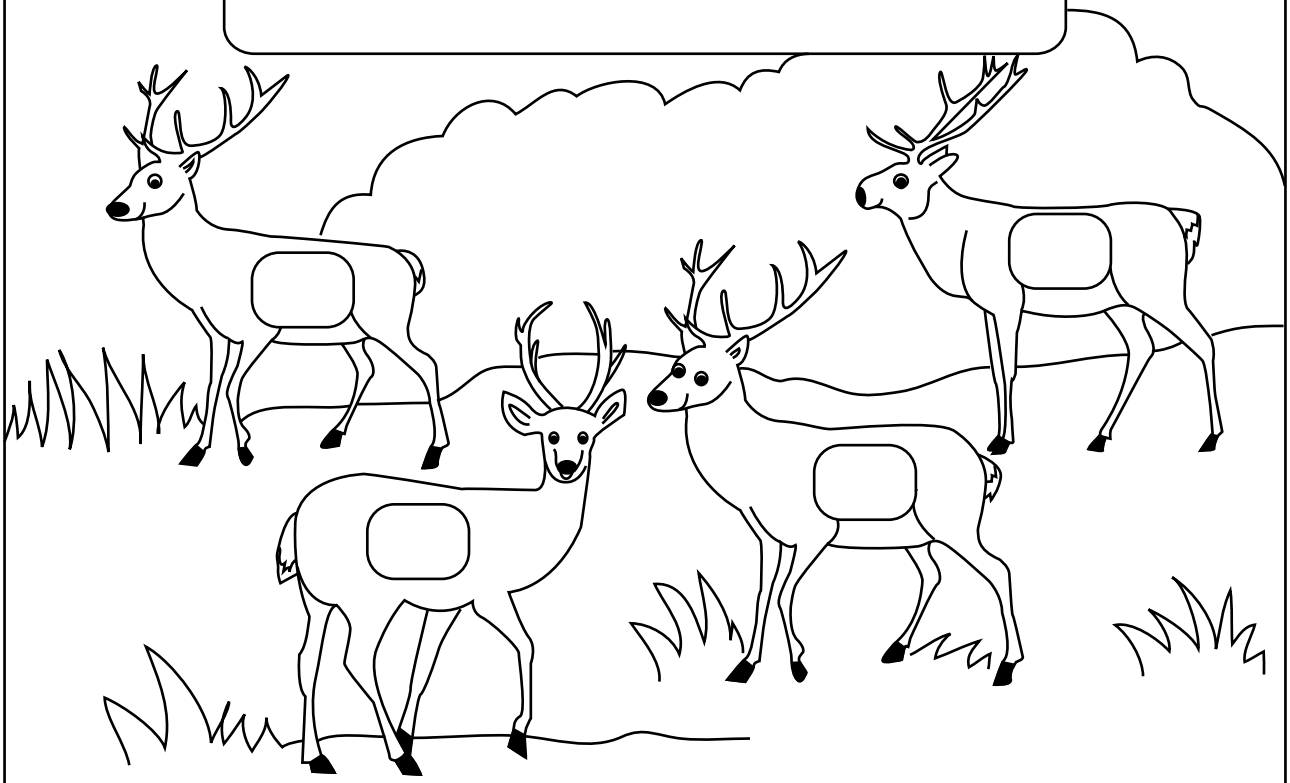

Połącz punkty od 1 do 5. Pokoloruj obrazek.

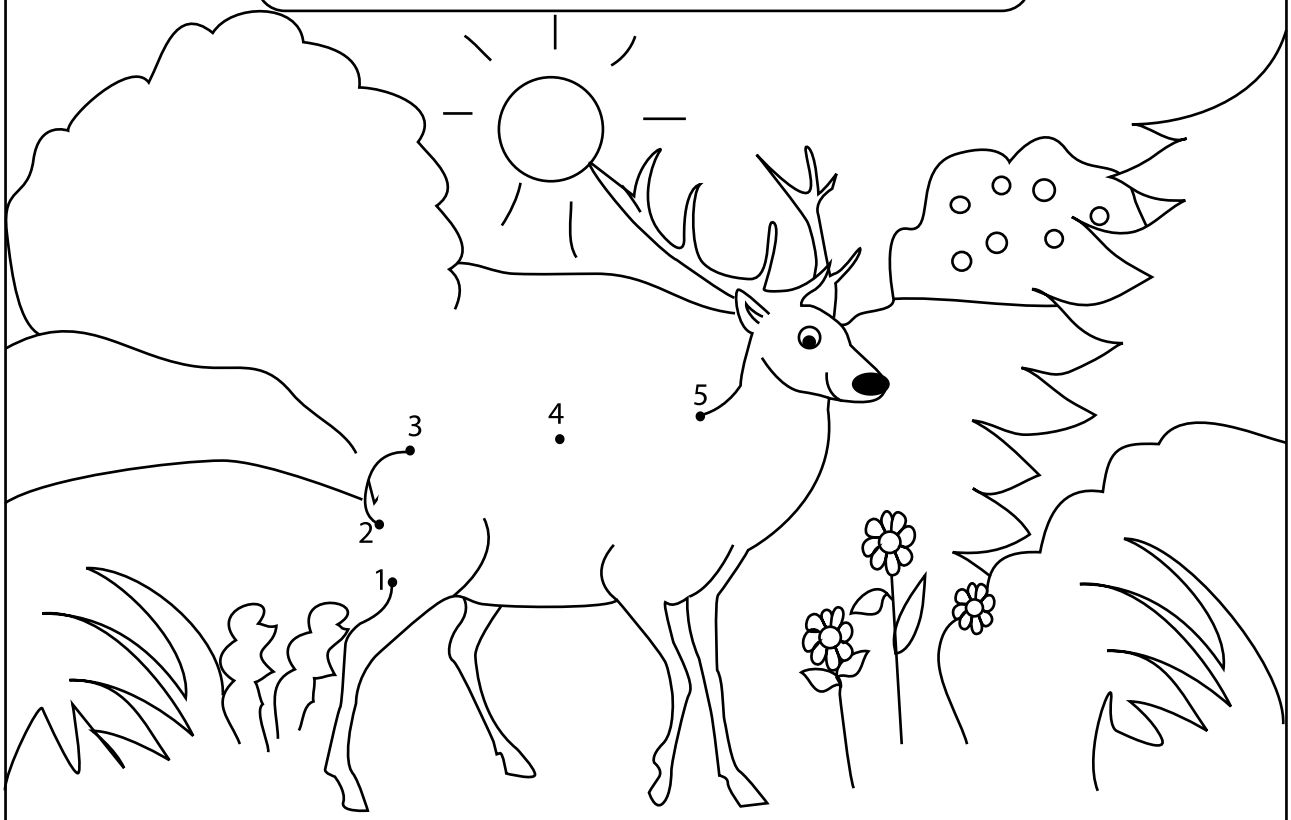

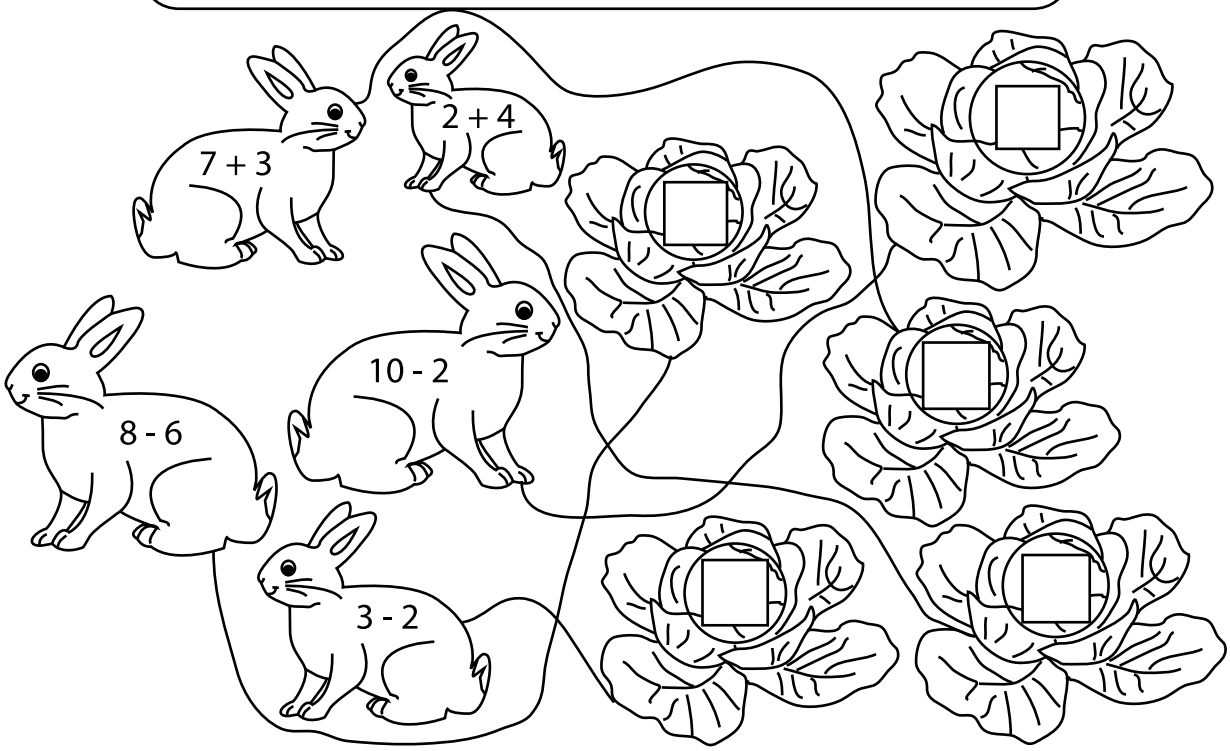

Wykonaj działania umieszczone na królikach,
a wyniki wpisz w odpowiednich kapustach.

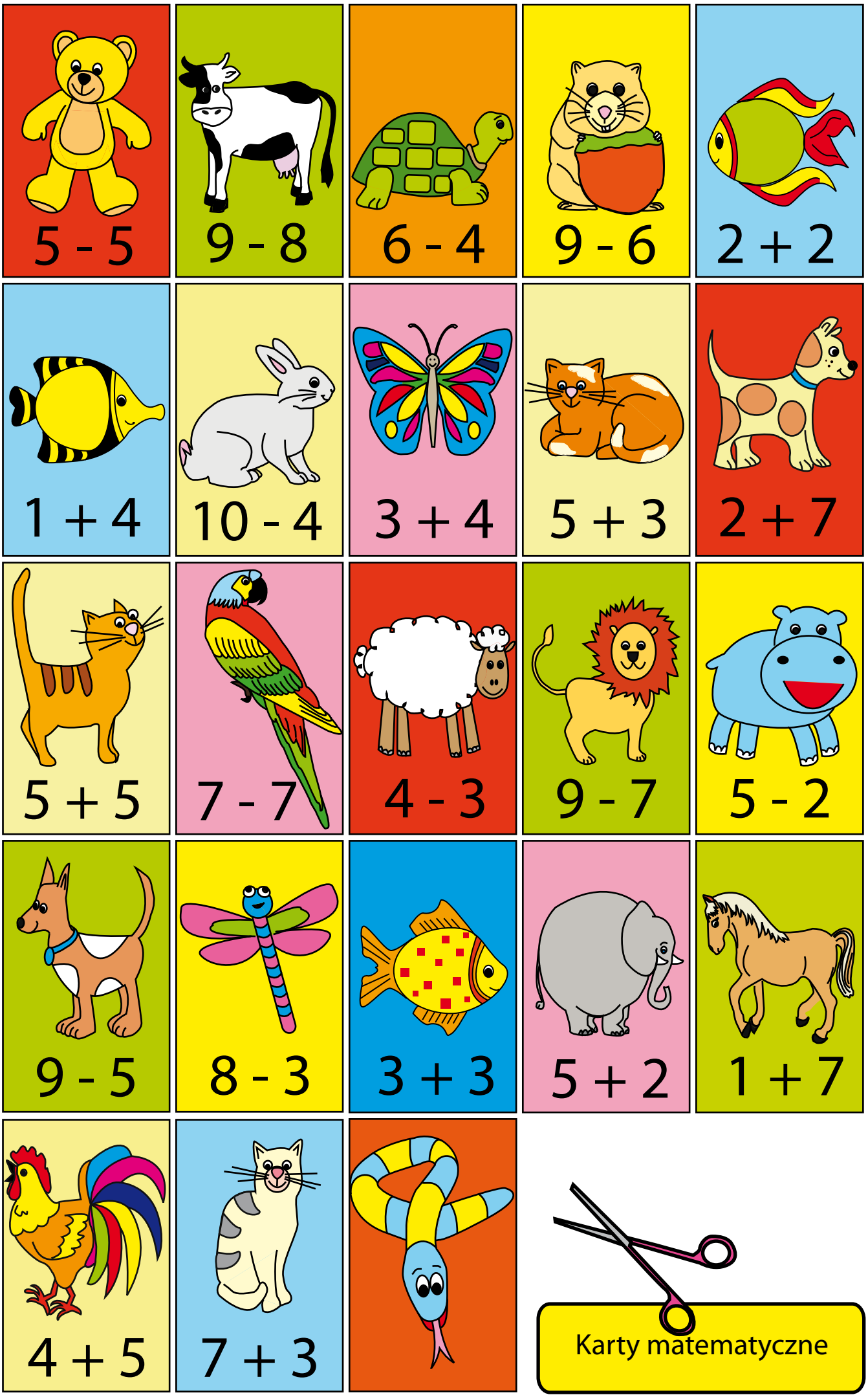

Odszyfruj i wykonaj działania. Wyniki zaszyfruj.

Szyfr:

□-1 ○-2 ⬡-3 ⬭-4 ☆-5 ◎-6 ▣-7 ⬬-8 ◺-9 ⬢-10

⬡ + ☆ =

▣ + ⬡ =

○ + ⬬ =

☆ + ☆ =

◎ + □ =

◺ + □ =

☆ - ⬭ =

⬢ - ▣ =

◺ - ▣ =

⬢ - ◎ =

5 - 5
9 - 8
6 - 4
9 - 6
2 + 2
1 + 4
10 - 4
3 + 4
5 + 3
2 + 7
5 + 5
7 - 7
4 - 3
9 - 7
5 - 2
9 - 5
8 - 3
3 + 3
5 + 2
1 + 7
4 + 5
7 + 3
Karty matematyczne